Flips and Turns 2

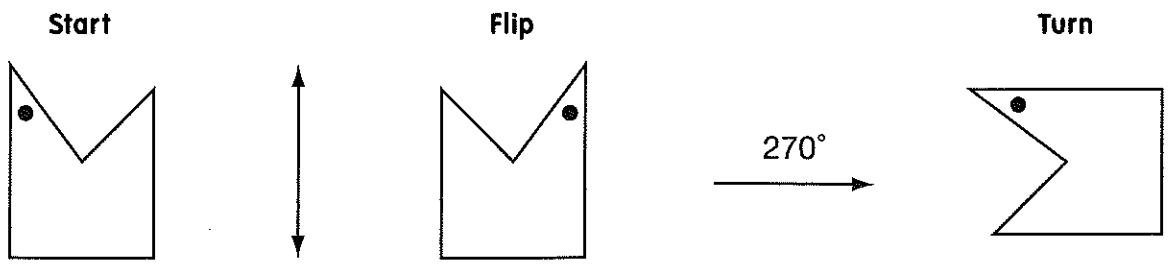

Do the flips and turns.
Draw the shapes.
All turns are clockwise.

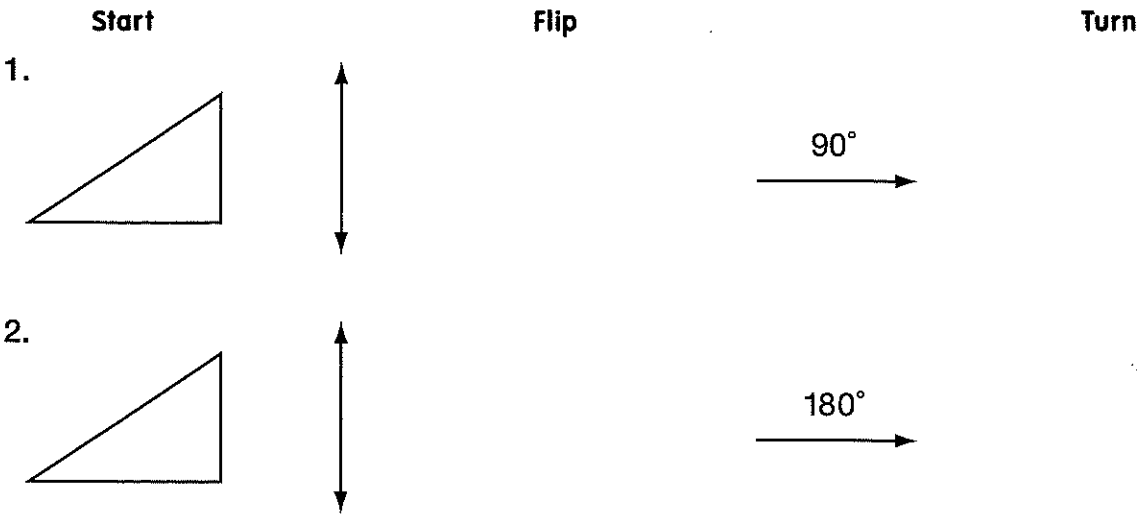

3.

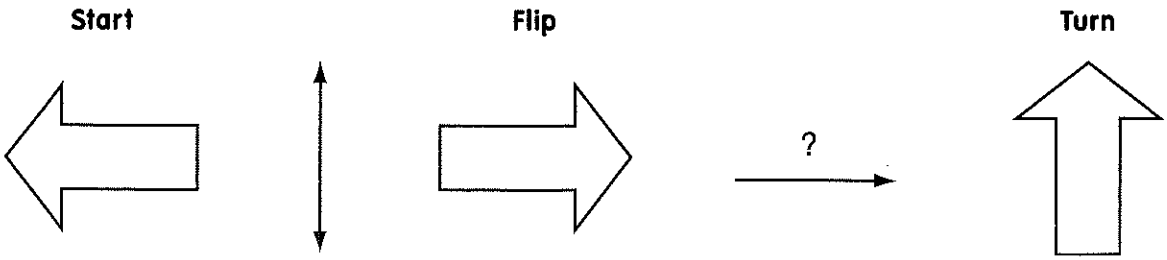

How many degrees was the figure rotated after the flip? _____°

Copyright © Wright Group/McGraw-Hill

Flips and Turns 3

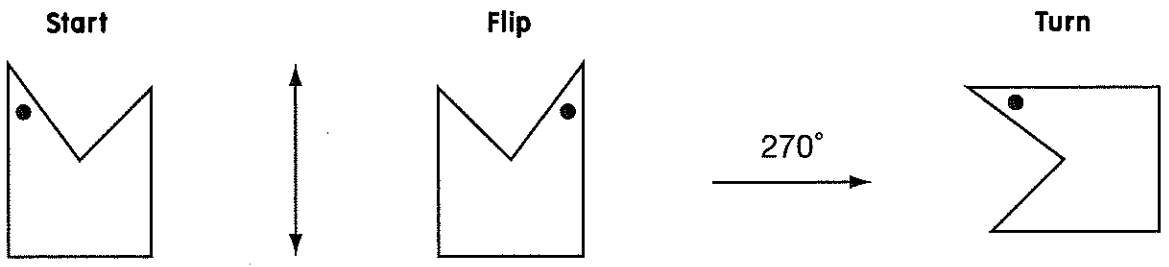

Do the flips and turns.
Draw the shapes.
All turns are clockwise.

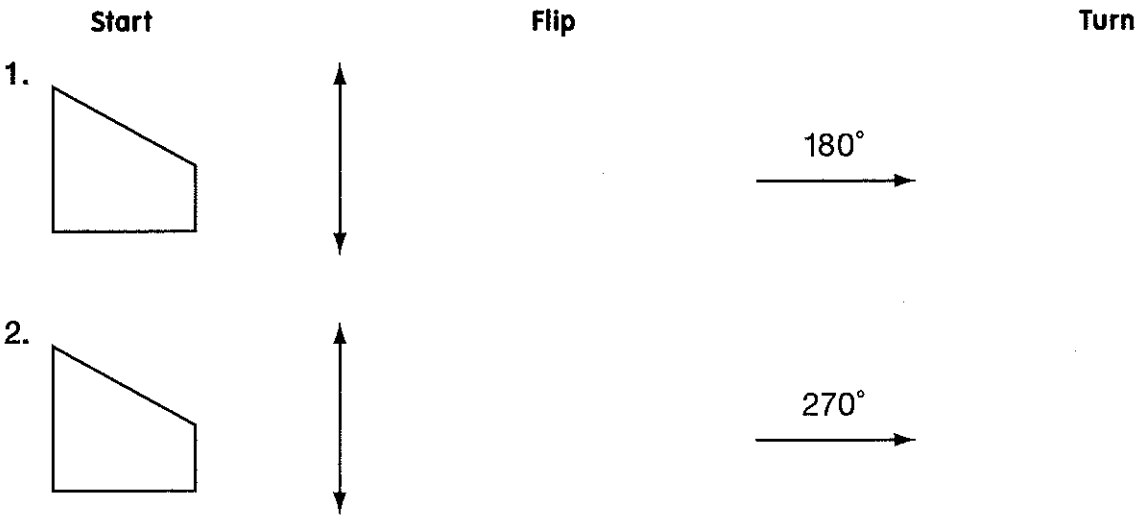

3.

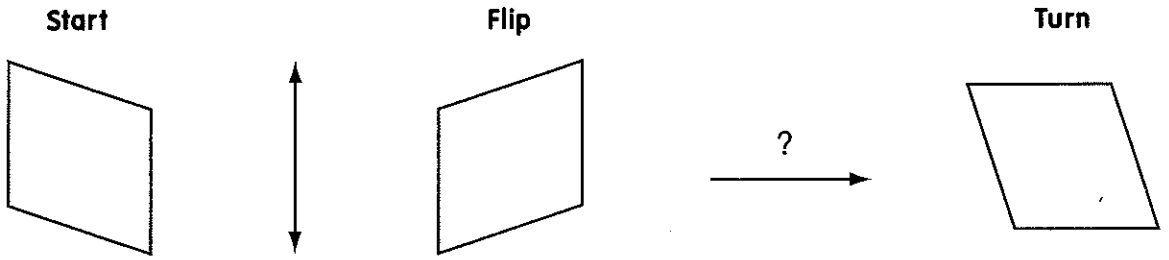

How many degrees was the figure rotated after the flip? _____°

Copyright © Wright Group/McGraw-Hill

Flips and Turns 4

Do the flips and turns.
Draw the shapes.
All turns are clockwise.

Start **Flip** **Turn**

1.

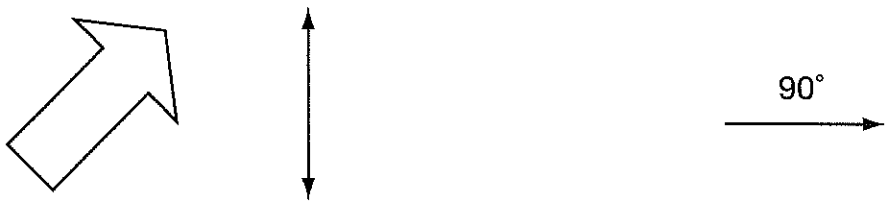

2.

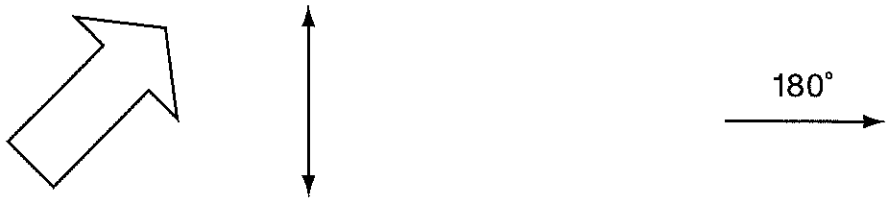

3.

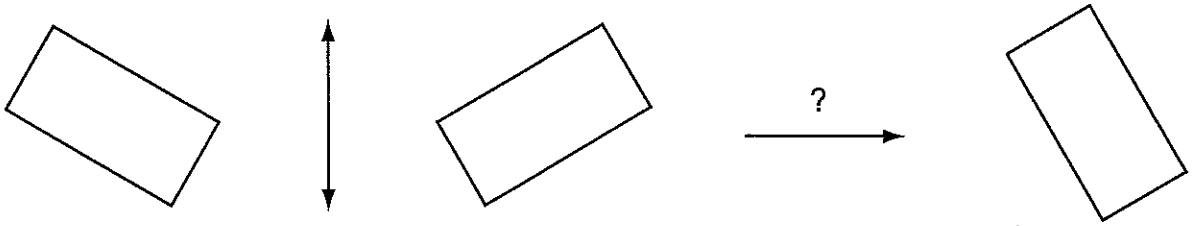

How many degrees was the figure rotated after the flip? _____°

Start **Flip** **Turn**

Copyright © McGraw-Hill

Flips and Turns 5

Do the flips and turns.
Draw the shapes.
All turns are clockwise.

Start **Flip** **Turn**

1.

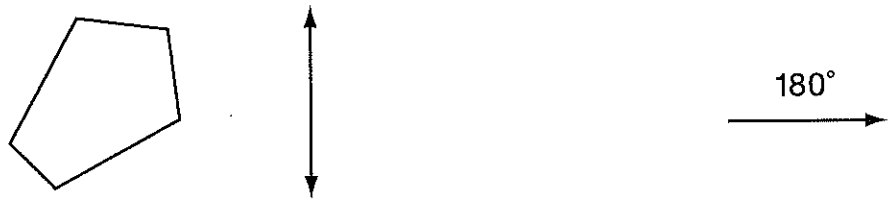

2.

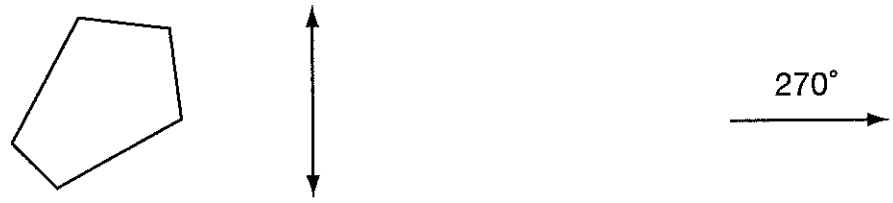

3.

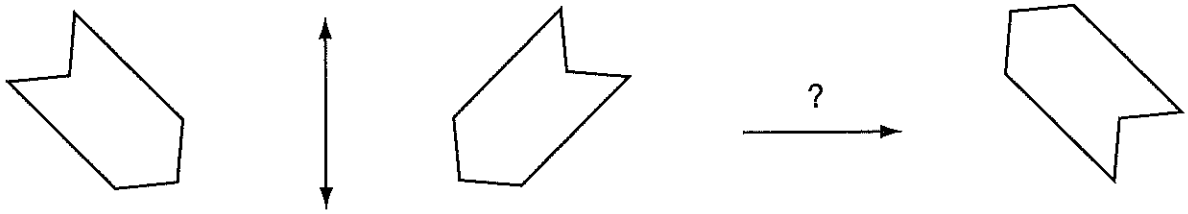

How many degrees was the figure rotated after the flip? _____°

Start **Flip** **Turn**

Copyright © Wright Group/McGraw-Hill

Flips and Turns 6

Do the flips and turns.
Draw the shapes.
All turns are clockwise.

	Start	Flip	Turn
1.	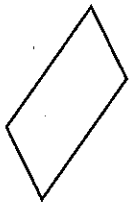	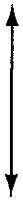	270° →
2.	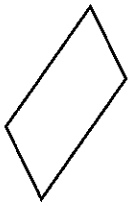	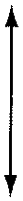	90° →

3. How many degrees was the figure rotated after the flip? _____°

Start	Flip	Turn
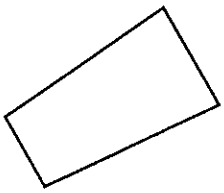	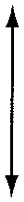	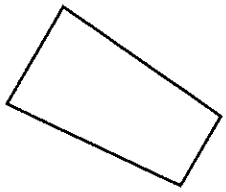 ? → 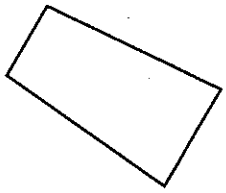

Copyright © Wright Group/McGraw-Hill

Solutions

Flips and Turns 1

1.

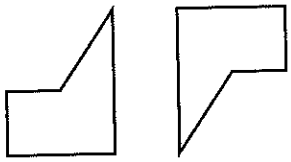

2.

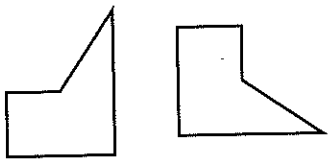

3. 90

Flips and Turns 2

1.

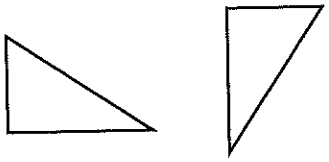

2.

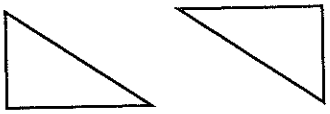

3. 270

Flips and Turns 3

1.

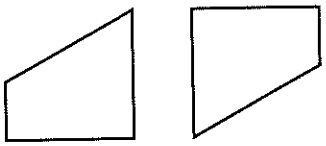

2.

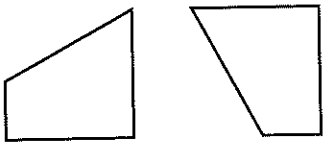

3. 90 or 270

Flips and Turns 4

1.

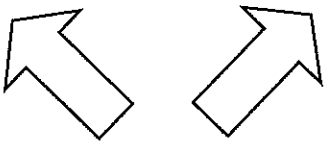

2.

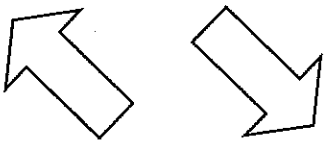

3. 90 or 270

Flips and Turns 5

1.

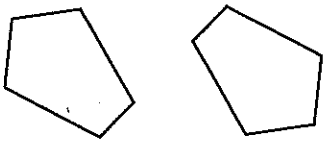

2.

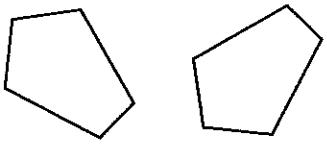

3. 90

Flips and Turns 6

1.

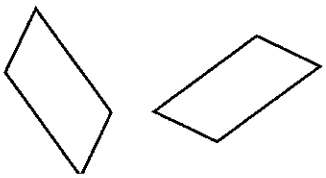

2.

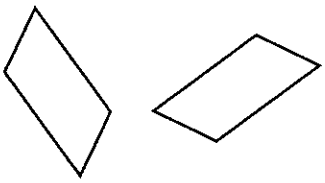

3. 180